# Chickens and rabbits

The farmer has chickens and rabbits.

They have a total of 15 heads and 40 feet.

How many are chickens and how many are rabbits?

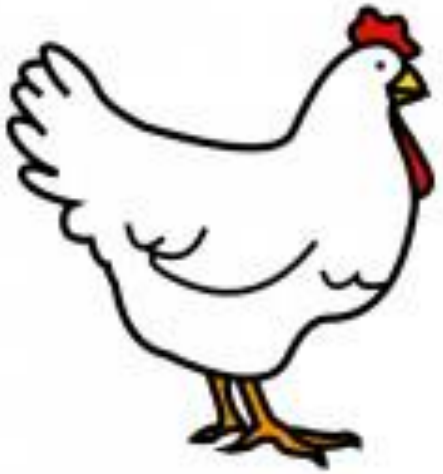

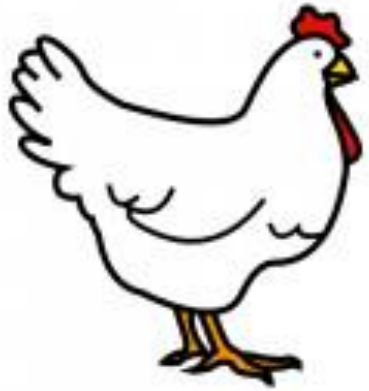

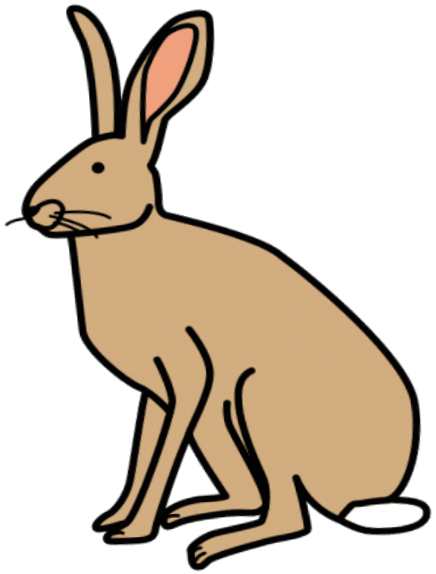

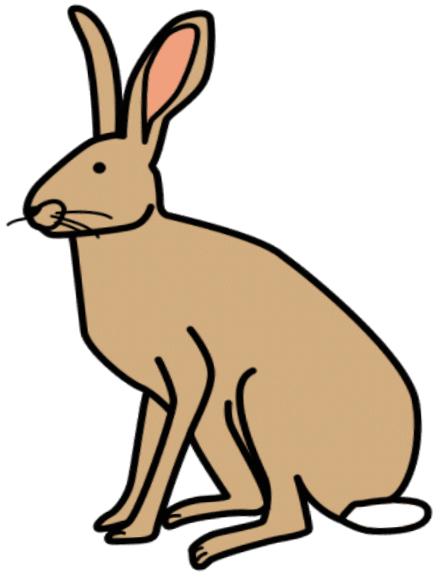

© Opikko, Leena Kokko

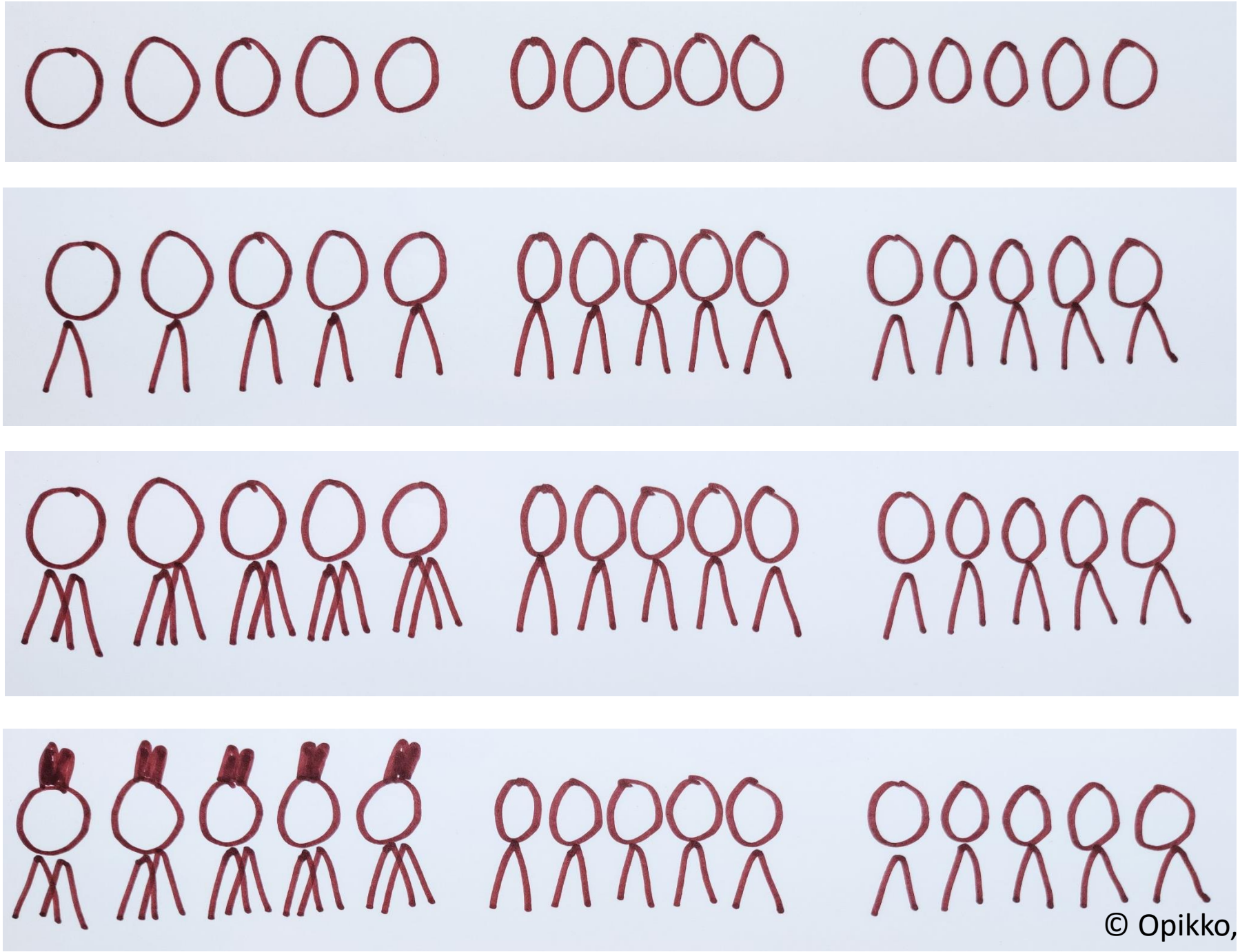

© Opikko, Leena Kokko